5.1.2 Solving Equations by Graphing **Name**_____

Equation	Algebraic Solution	Sketch of Graph
$3(x+6)=9$	**Strategy:** _____	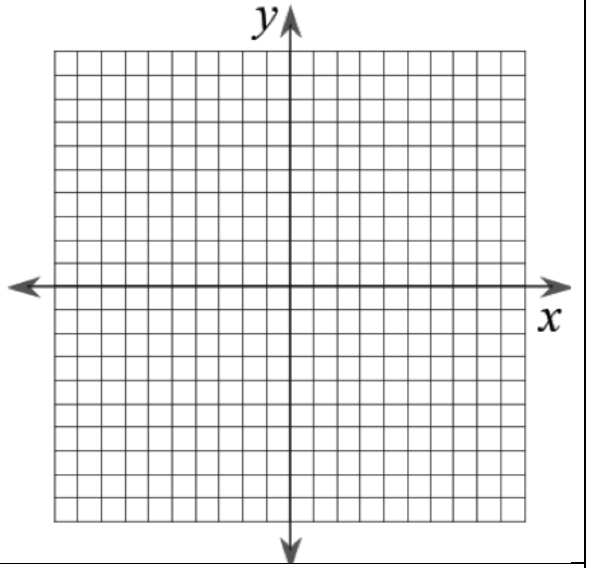
$\sqrt{2x+3}=x$	**Strategy:** _____	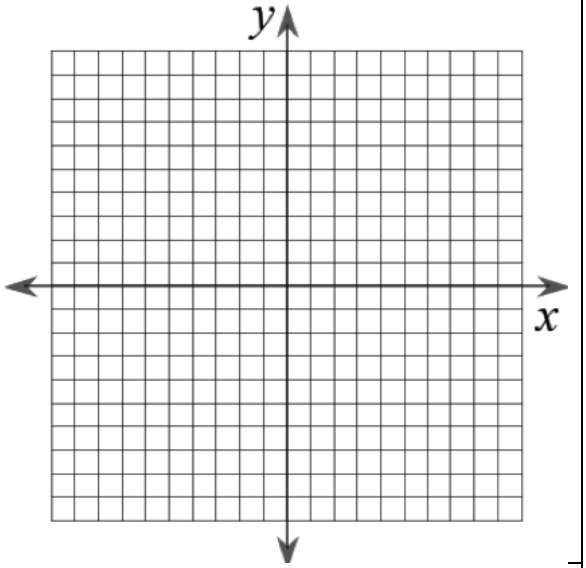
$2x^2+5x-3=x^2+4x+3$	**Strategy:** _____	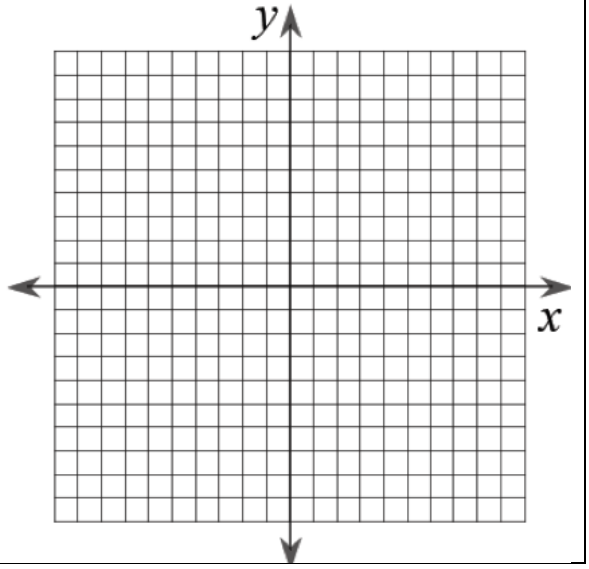